SHIRE HORSE SOCIETY

Theory Written Test

Name:……

1. Identify the following vehicles : **a Dray, a Spring Cart and a Lorry/Waggon.**

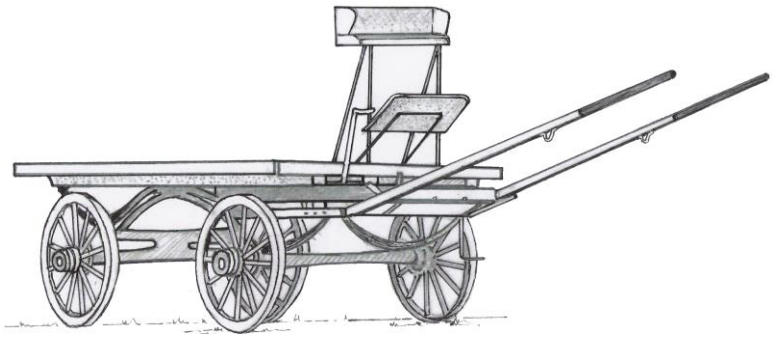

……

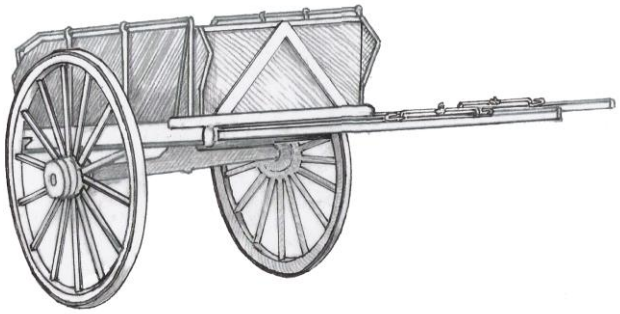

……

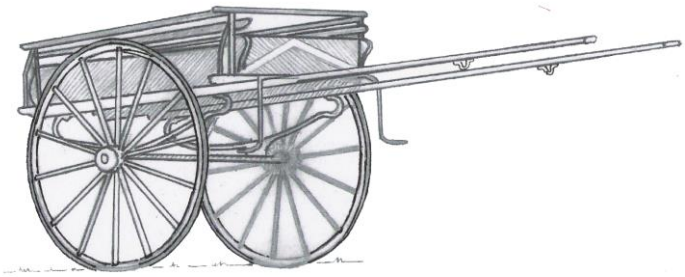

……

2. Identify the following sets of harness: **Dray harness, Pair/ team harness and Long Flap Saddle Delivery harness.**

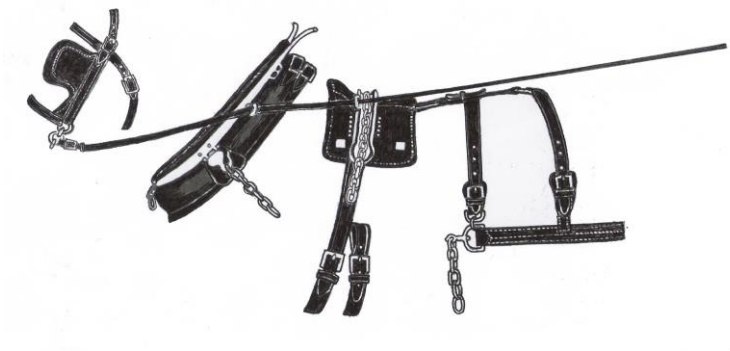

……

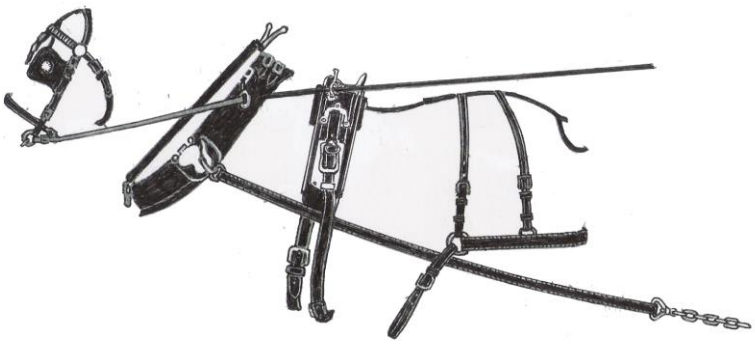

……

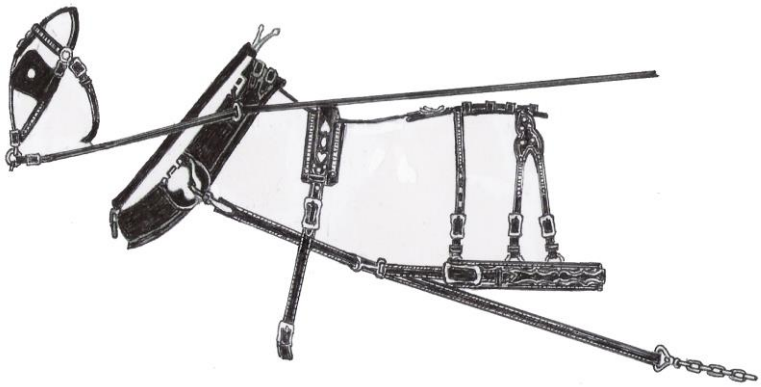

……

3.

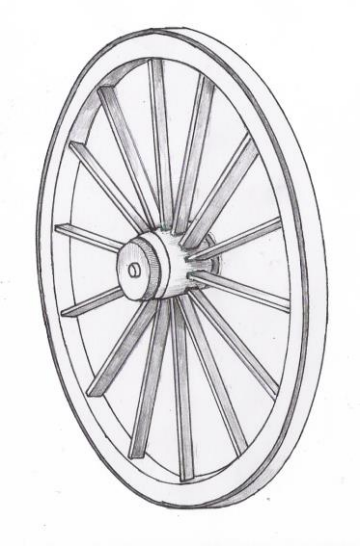

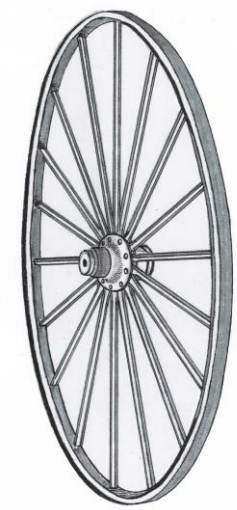

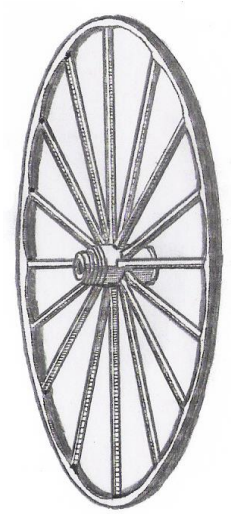

Identify the following wheels: **Wooden hub (staggered spoke), Dray pattern and Sarven.**

....

4.

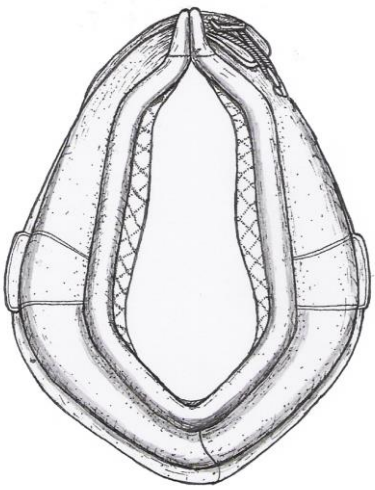

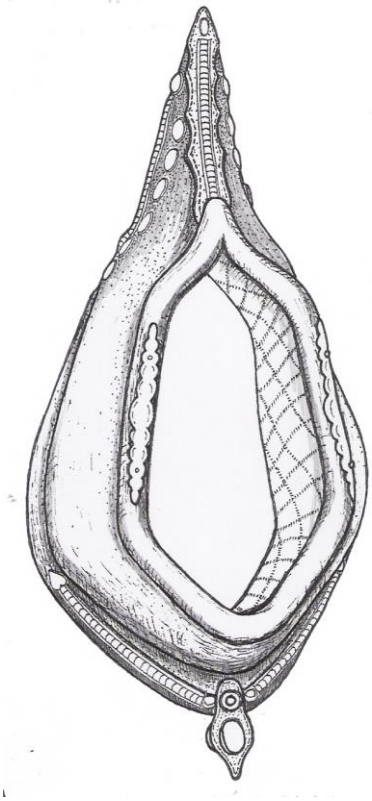

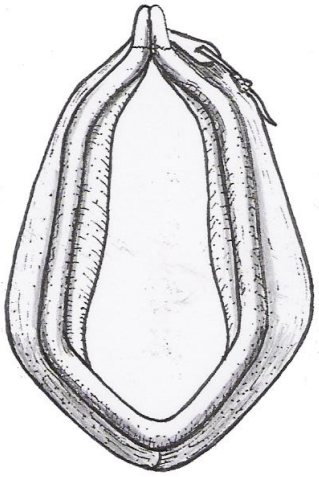

Identify the following collars**: Scotch collar, Draught collar and Delivery / Van collar.**

....

5.

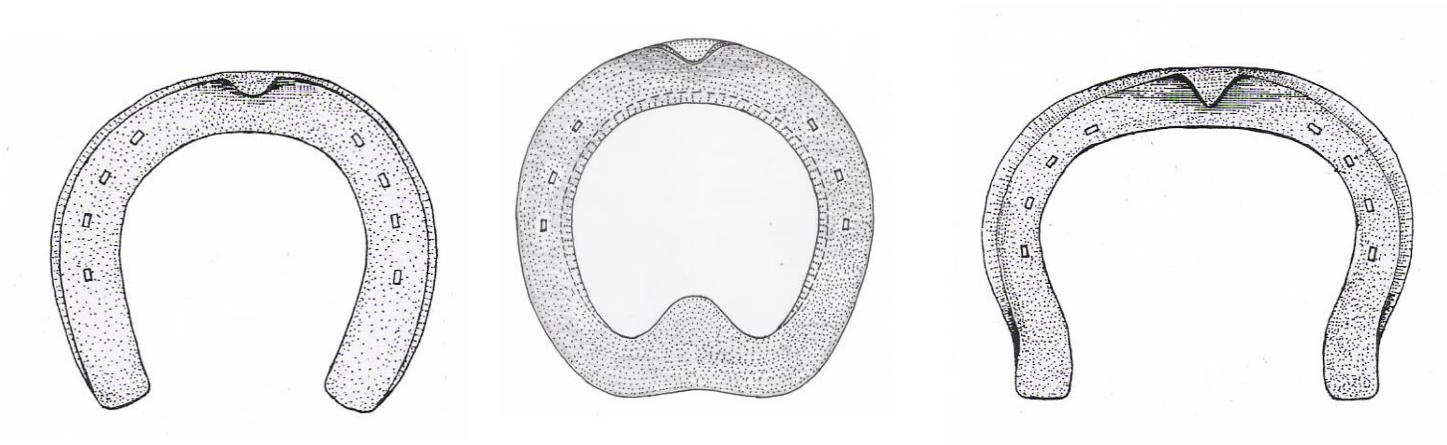

Identify the following front shoes: **a Bevelled Show shoe, a Work shoe and a Therapeutic Heart Bar shoe.**

....

6.

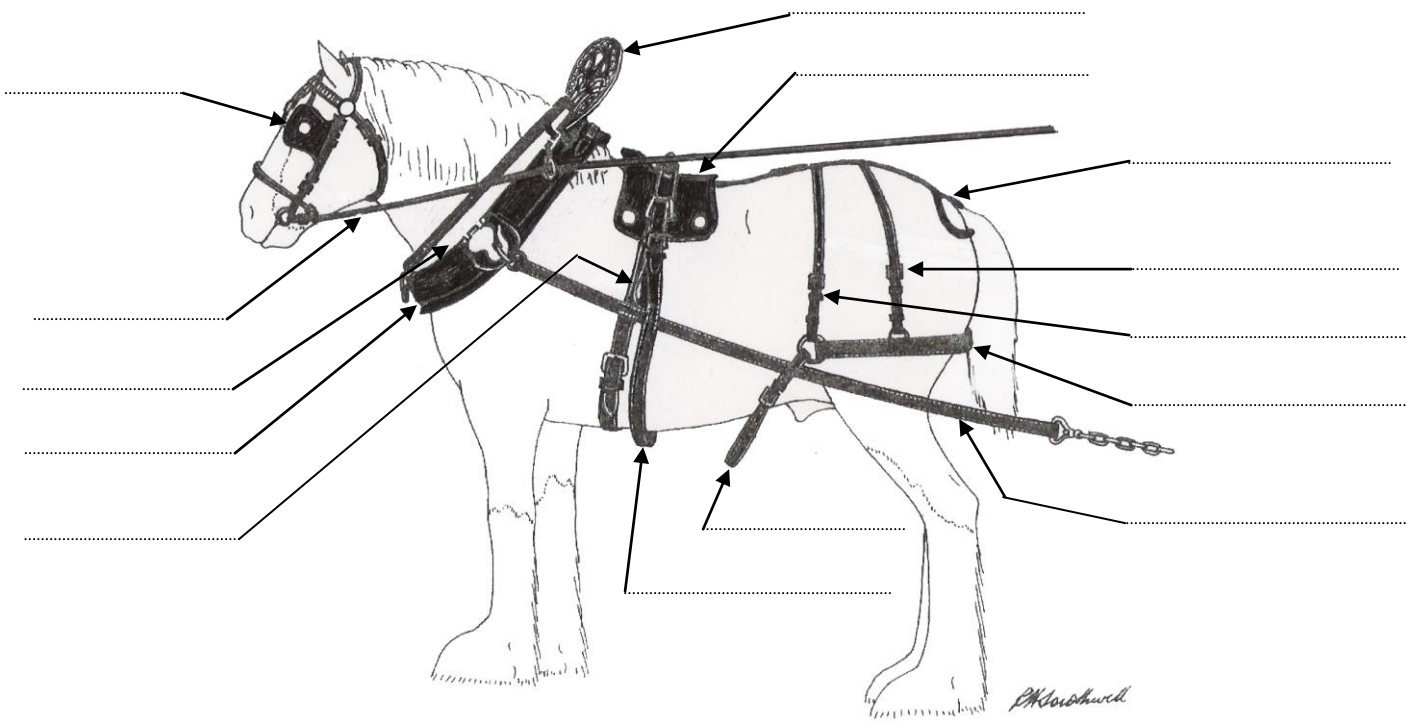

On the following diagram of a set of single harness identify each part listed **Winkers, Reins, Hip strap, Hames, Dock, Breeching straps, Collar, Cart saddle, Loin strap, Backband, Shaft Tugs, Housen, Traces and Breeching Seat.**

7. Consider the following points. When judging a led Shire horse, how would you consider these in your overall assessment of the horse. Explain your reasons on the paper provided.

Height Action Colour Conformation Dress of Handler Behaviour of Horse
Presentation of Horse Soundness Stamp of a Shire Correct Shoeing

8. All heavy horse breeds share similarities in their desired features. Briefly describe, on the paper provided, the main differences in features or weight given to features, of a Shire, a Clydesdale and a Percheron.